KS2 Maths Skills Organiser presents GENIUS MATHS
you are using the 2017 Edition
TIME TO UPDATE CLICK HERE to 2019

READING SCALES

Help Code : 037

15

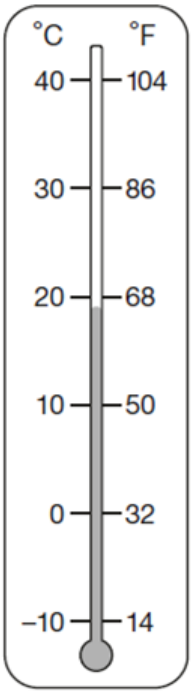

This thermometer shows temperatures in both °C and °F.

Work out what **25 °C** is in °F.

Show your method

°F

Chen pours 165 millilitres of milk into a measuring jug.

Draw an arrow on the jug to show the level of the milk.

5

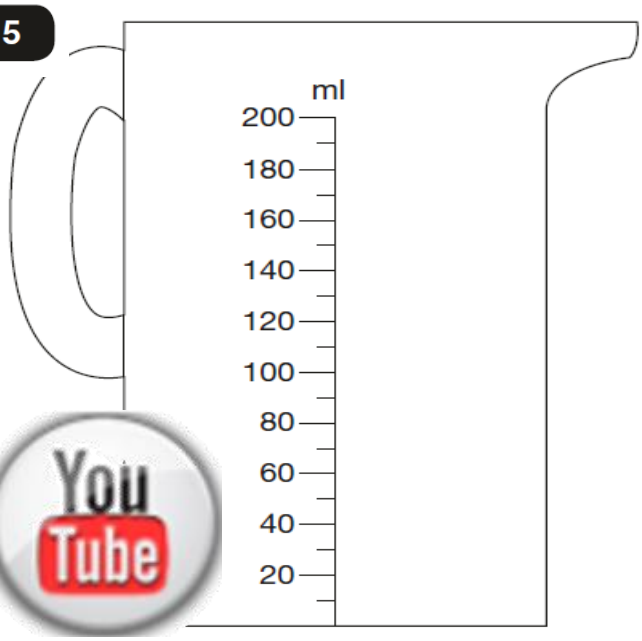

1

Ali puts these five numbers in their correct places on a number line.

511 499 502 555 455

Write the number **closest** to 500

Write the number **furthest** from 500

2019 Organiser Out Now... All-New ***Arithmetic Ninjas, Paired Domino Activities, Self-Marking Papers, One Page Wonders*** and new Tutorial videos for last Summer's **SATs**. Try it free ***press here***!

2

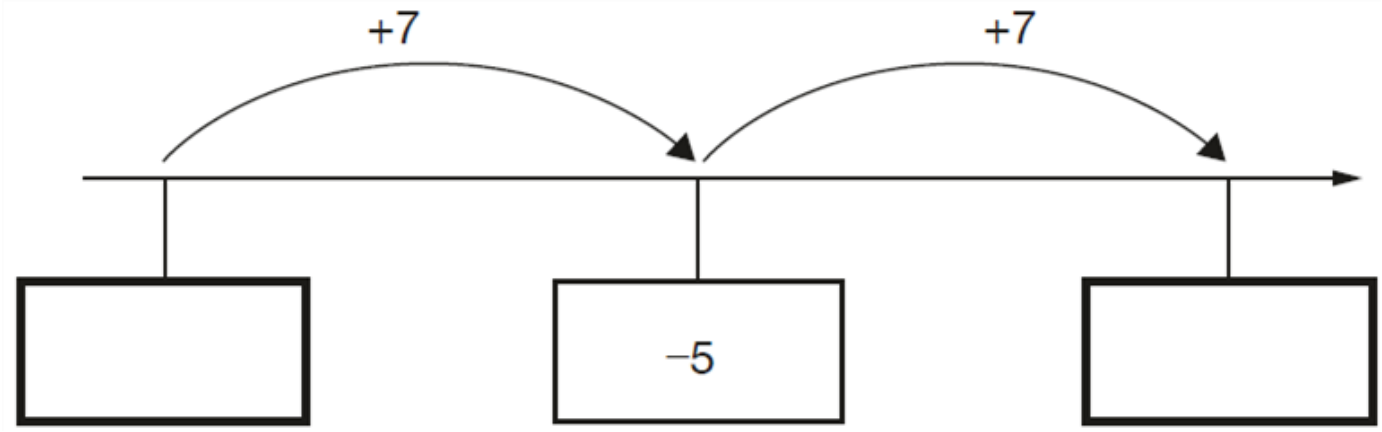

Here is part of a number line.

Write the missing numbers in the boxes.

12 What number is halfway between 1.4 and 2.1?

Help Code : 037

Y6 SATs Reading + Number BOOSTER

2011A KS2 Q14

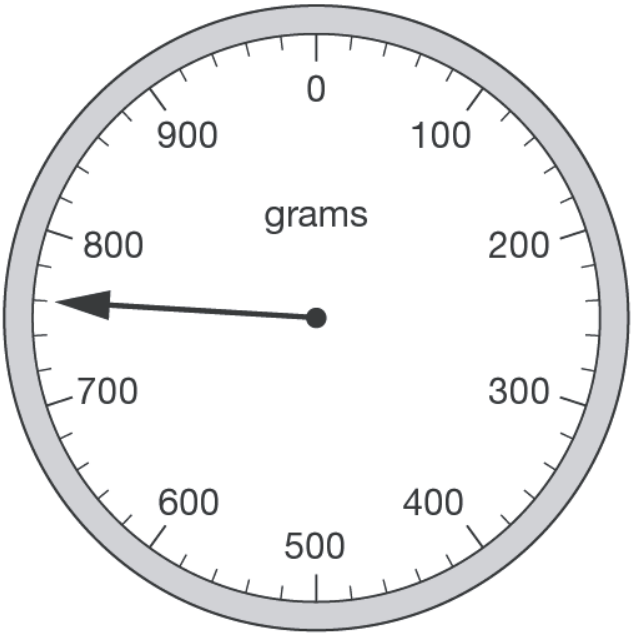

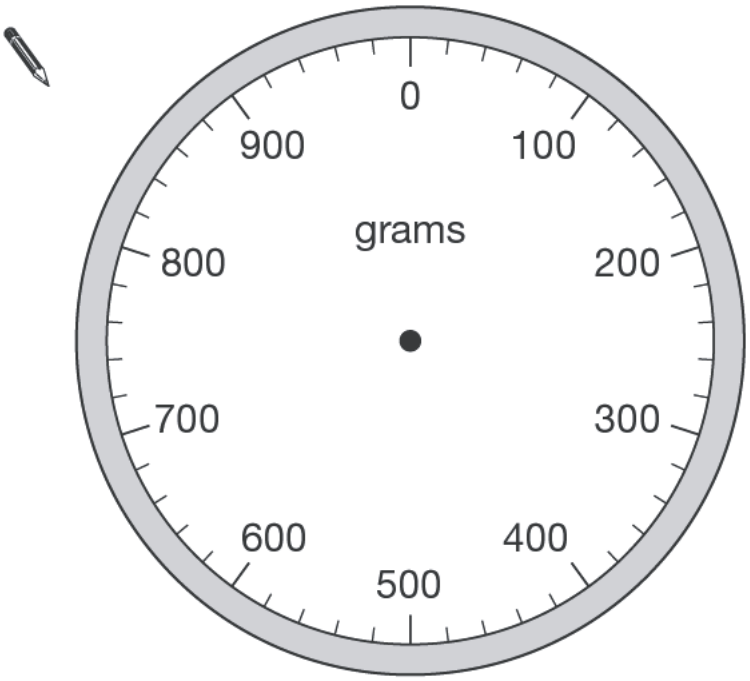

Joe places some apples on a weighing scale.

The pointer shows the mass of the apples.

He takes away one apple.

The mass goes down by 120 grams.

Draw the pointer in its new position on the scale below.

2009A KS2 Q16

This container has 900 millilitres of water in it.

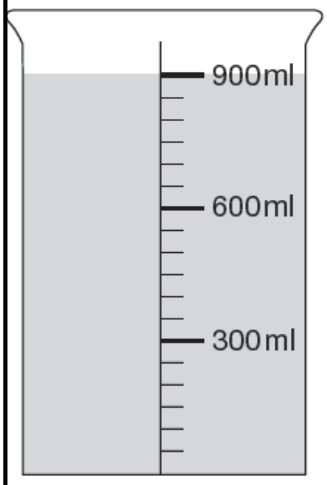

Lara pours out some water so that it looks like this.

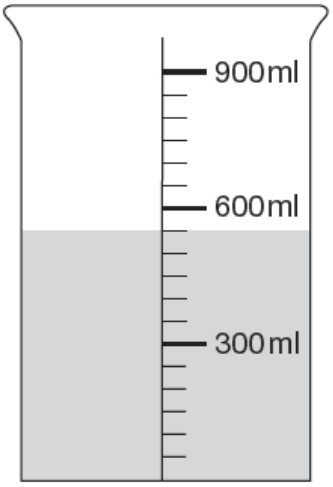

How much water has Lara poured out?

ml

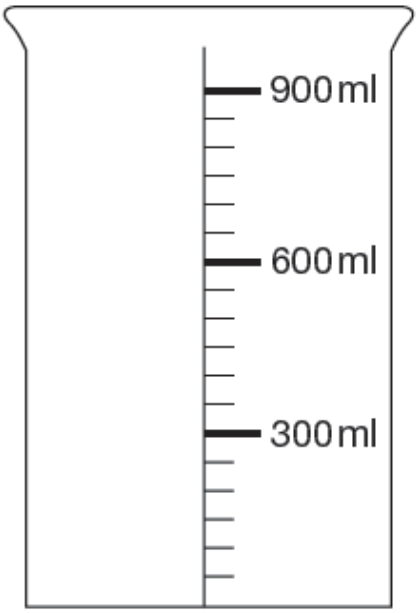

Then she pours out another 150ml of water.

Draw an arrow (→) to show the new level of the water.

2008A KS2 Q22

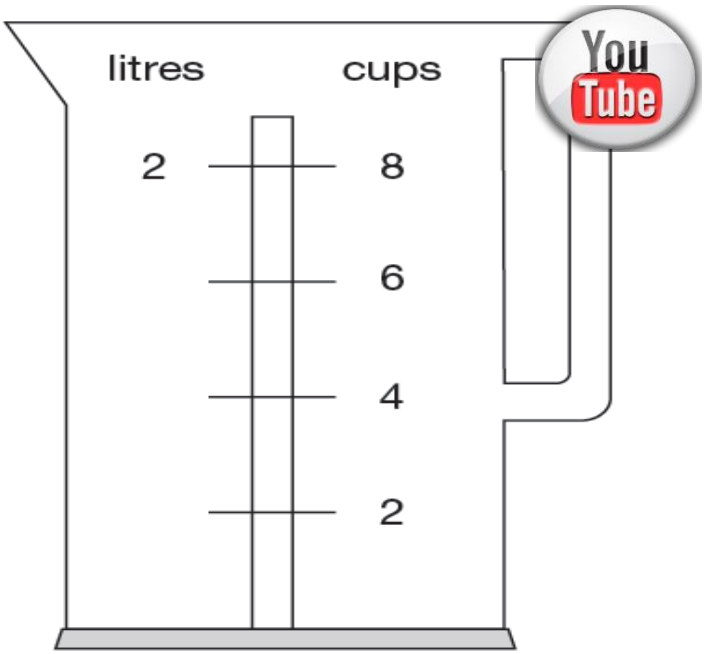

Nisha's kettle holds 2 litres of water.

How many millilitres are equal to 1 cup?

ml

2007A KS2 Q13

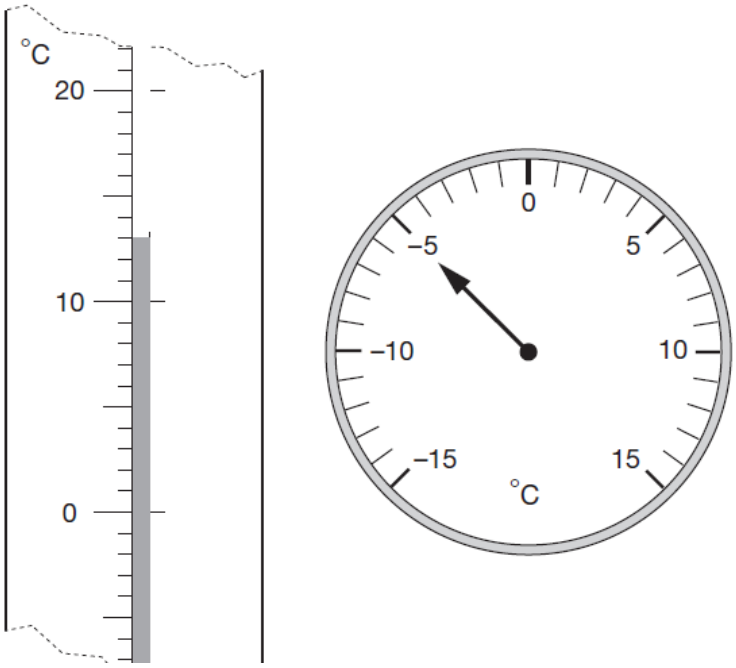

Here are two thermometers.
They show two different temperatures.

What is the **difference** between the two temperatures?

degrees

2006A KS2 Q14

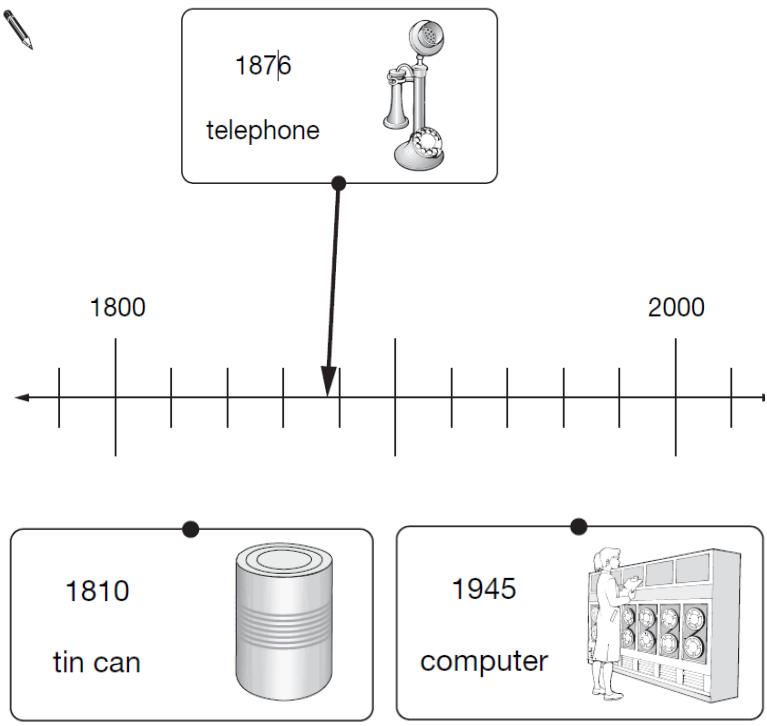

Here is part of a time line.

Draw a line from each invention to the correct point on the time line.

One has been done for you.

2005A KS2 Q23

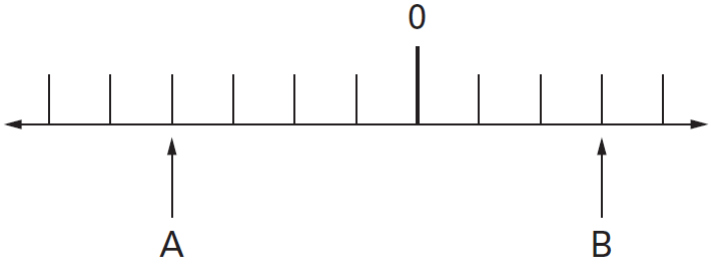

A and **B** are two numbers on the number line below.

The **difference** between **A** and **B** is 140

Write the values of **A** and **B**.

Show your **working**. You may get a mark.

A =

B =

2004A KS2 Q16

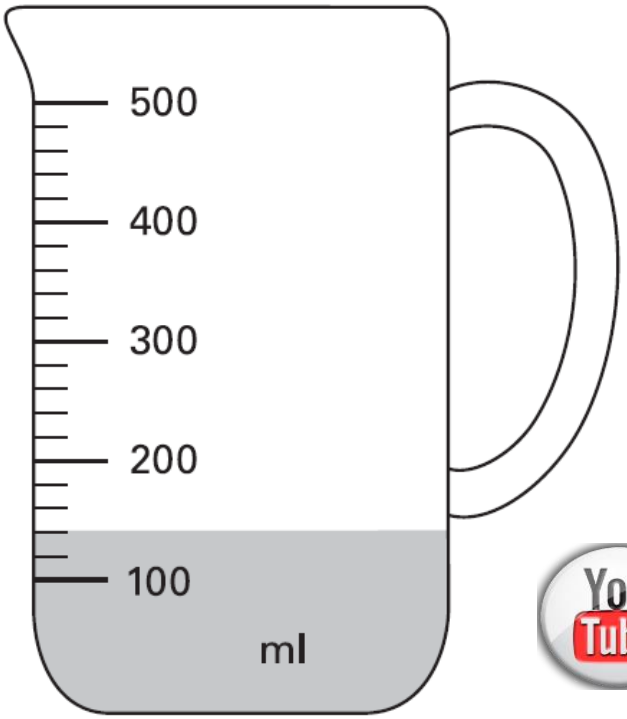

Mr Khan makes a blackcurrant drink for a party.

He pours blackcurrant squash into a jug.

How much water must he add to make **500 millilitres** of drink?

ml

2003A KS2 Q2

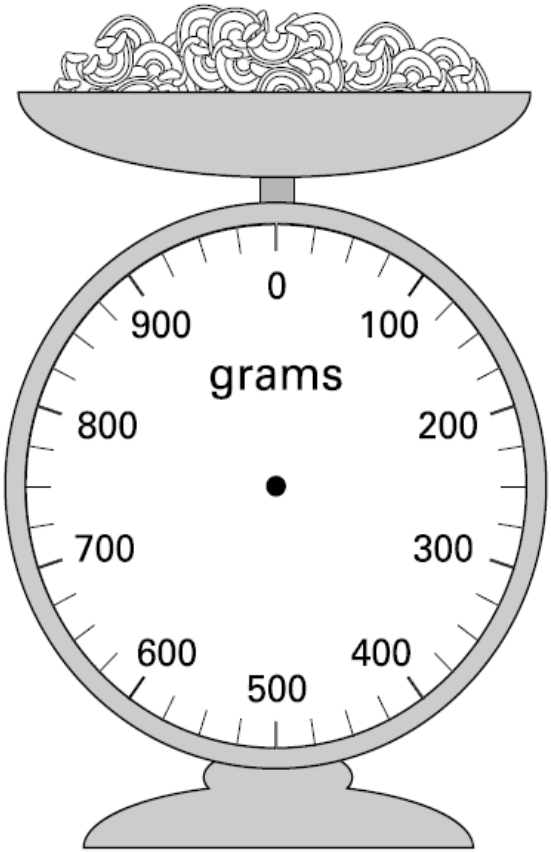

Jamie is cooking pasta.

He weighs 350 grams of pasta.

Draw an arrow on the scale to show 350 grams.

2000A KS2 Q8

These are the temperatures in York and Rome on a day in winter.

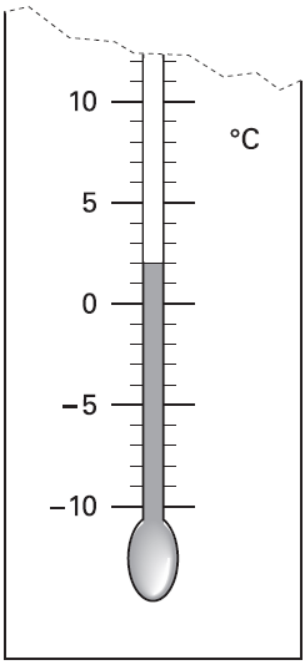

York

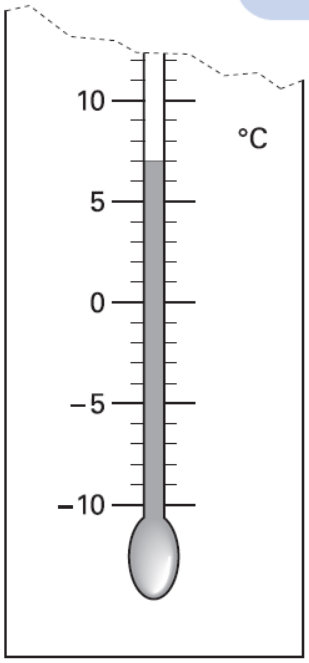

Rome

How many degrees **colder** is it in York than in Rome?

°C

On another day, the temperature in York is **4°C**

Rome is **7 degrees colder** than York.

What is the temperature in **Rome**?

°C